CHIGWELL SCHOOL

# 7+ ARITHMETIC

## SPECIMEN PAPER

## Time allowed: 30 minutes

**Write your full name: .....**

## INSTRUCTIONS

**Try as many questions as you can**

**Do not worry if you do not finish them all**

**Show your working out in the space under each question**

**Write your answers clearly on the dotted lines unless you asked to do something different**

**You may not use a calculator**

**Write down the answers to these questions.**

1. 13 + 6 = .....

2. 25 + 9 = .....

3. 32 - 5 = .....

4. 22 + ..... = 40

5. 9 x 3 = .....

6. 12 x ..... = 48

7. 30 ÷ 5 = .....

8. Half of 50 = .....

9. Double 15 = .....

10. Find a quarter of 16 = .....

**11. Write these numbers in <u>figures</u>:**

**Seventy nine .....**

**Two hundred and twenty three .....**

**Nine hundred and seven .....**

**12. Write these numbers in <u>words</u>:**

**551 .....**

**712 .....**

---

**13. Fill in the missing numbers**

| | | | | | | | |
|---|---|---|---|---|---|---|---|
| **1** | **5** | **9** | | **17** | | | **29** |

| | | | | | | | |
|---|---|---|---|---|---|---|---|
| **52** | **48** | | **40** | | **32** | | **24** |

**14.** **There were 32 children in a classroom. 6 children were unwell one day and stayed at home.**

**How many children came into school that day?**

**..... children**

---

**15.**

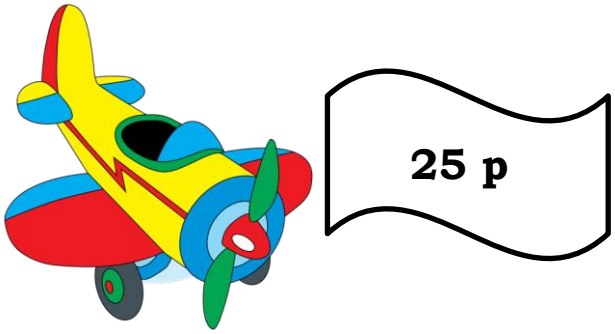

**Phoebe has £1.20 pocket money. She wants to buy as many planes as she can.**

**a)** **How many can she afford to buy? .....**

**b)** **How much money will she have left over?**

**.....**

**16.**

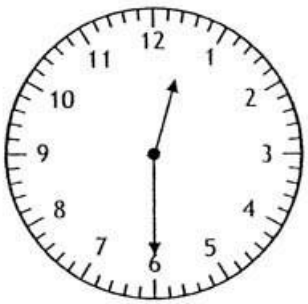

**Sophie looks at the clock.**

**In three-quarters of an hour it will be lunchtime.**

**a) Write the time the clock will show when it is lunchtime**

.....

**b)**

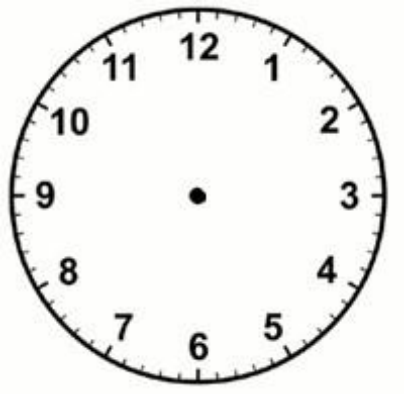

**Draw the hands on the clock to show when lunchtime is.**

---

**17.**

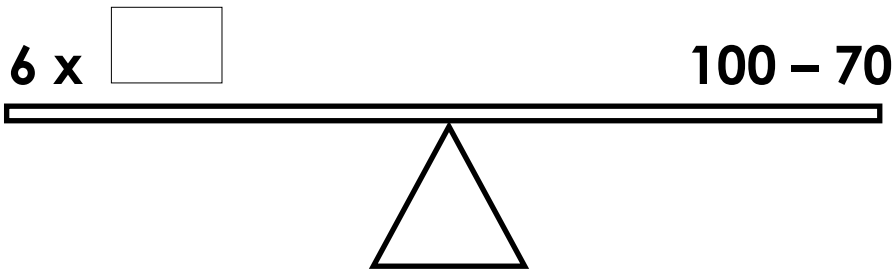

**Each side of the number balance has the same answer.**

**Write in the missing number.**

**18.** **Dan chose a number.**

**He multiplies it by 5 then he subtracts 8.**

**His answer was 37.**

**What number did he choose?**

**.....**

**19.**

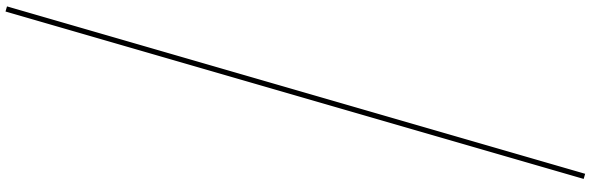

**Measure this line using a ruler.**

**..... cm**

---

**20.** **A woman bought a pack of 150 envelopes. After using 55 and giving 10 away, how many did she have left?**

**..... envelopes**

---

**21.** **Who has more legs, three pigs or five people?**

**..... because they have ..... legs**

**22.** **A swimming pool is 12 metres long, Jessica swims 4 lengths. How many metres does she swim?**

**..... metres**

---

**23.** **In the Chigwell School shop, pencils cost 13p, rulers cost 21p and a rubber costs 17p.**

**Find the cost of the following:**

**a)** **2 pencils?**

**.....**

**b)** **2 rulers and a rubber?**

**.....**

**c)** **If you bought 1 pencil, 1 ruler and 1 rubber, how much change would you get from £1?**

**.....**

**24.**

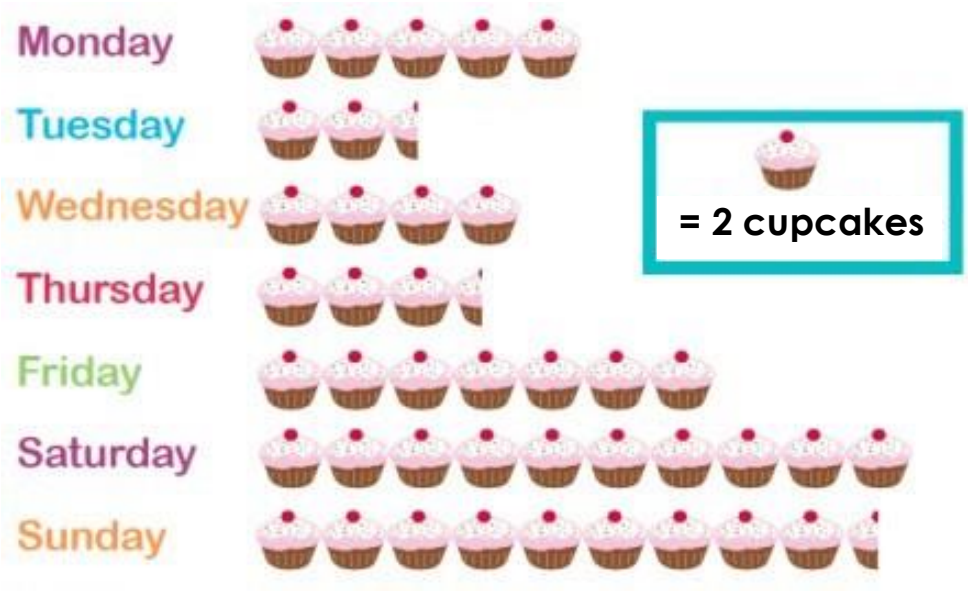

**This pictogram represents how many cupcakes were eaten each day in a café in a week.**

**a) How many cupcakes were eaten on Monday? .....**

**b) How many more cupcakes were eaten on Friday than Thursday?**

**.....**

**c) How many cupcakes were eaten during the weekend?**

**.....**

---

**25.**

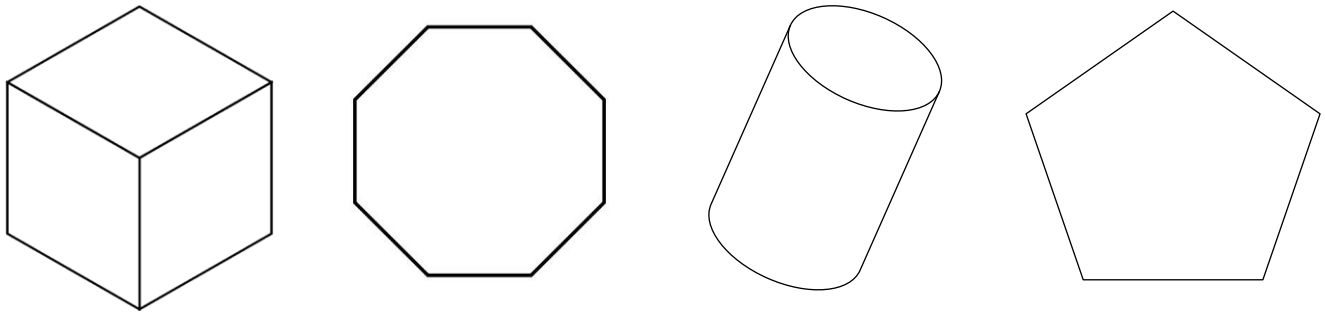

**Write the name of each shape beneath them**

**.....** **.....** **.....** **.....**

**26.**

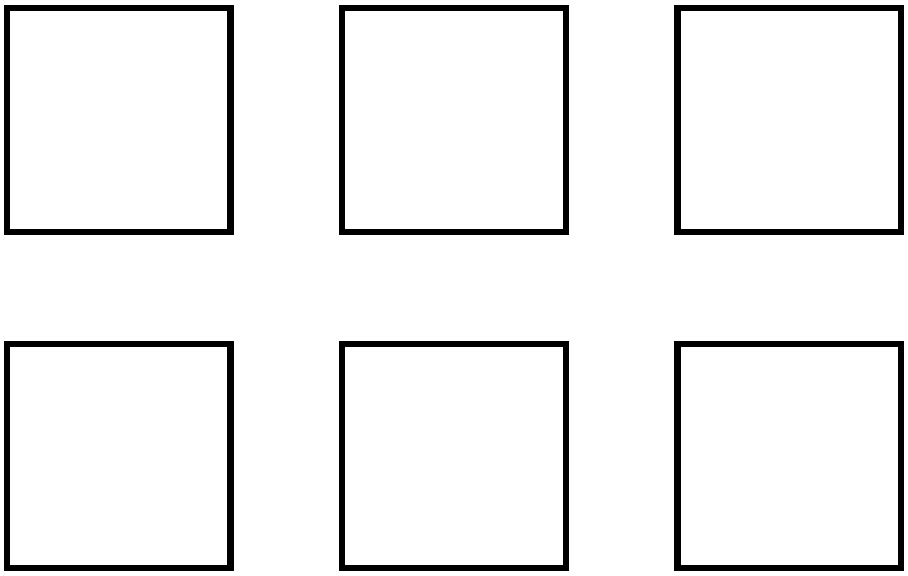

**Use the clues to colour the squares below**

**Blue is between green and red**

**Orange is below green**

**Yellow is to the left of both purple and orange**

---

**27. There are 40 chairs in a room. The teacher asks the children to move the chairs into rows of 6.**

**a) How many rows can the children make?**

**.....**

**b) How many chairs are left over?**

**.....**